Mode

Name _____

Key Concept and Vocabulary

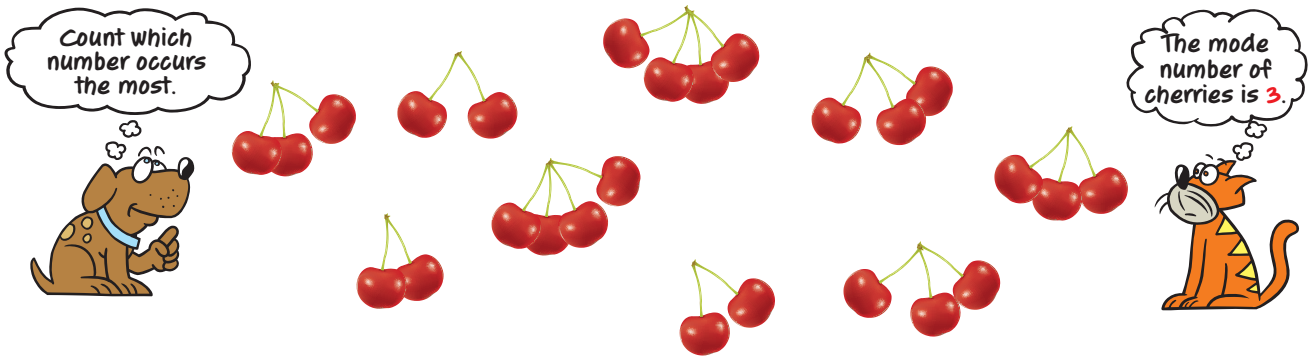

PRACTICE MAKES *PURR*-FECT™

Check your answers at BigIdeasMath.com.

1. PROPELLERS Find the mode number of propeller engines.

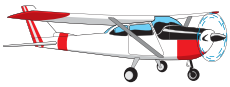

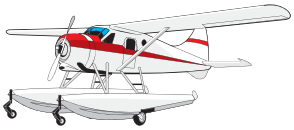

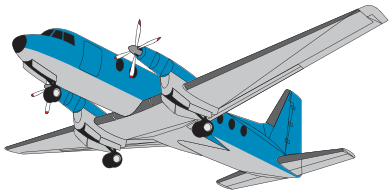

Mode = _____

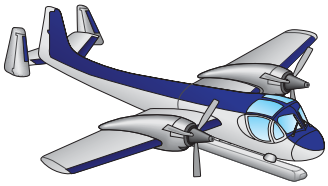

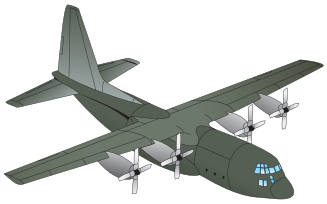

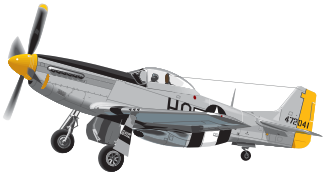

2. SALMON WEIGHTS Find the mode of the salmon weights. Include the units in your answer.

Mode = _____

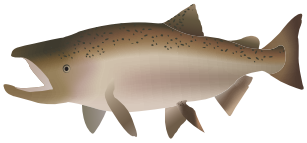

24 lb

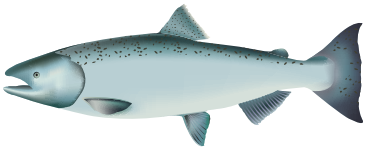

25 lb

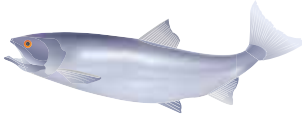

18 lb

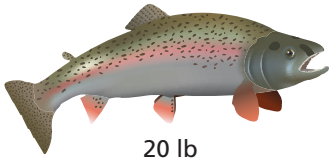

20 lb

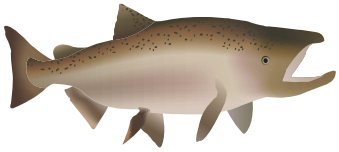

24 lb

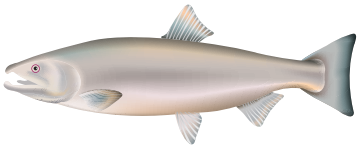

24 lb

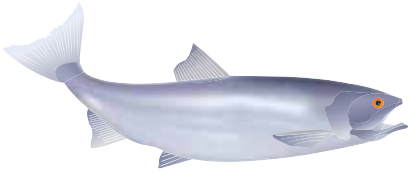

23 lb

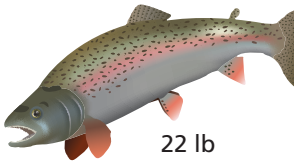

22 lb

Copyright © Big Ideas Learning, LLC